MR PRINTABLES
mrprintables.com

Optical Illusion Lunch Box Notes

http://www.mrprintables.com/optical-illusion-lunchbox-notes.html

Copyright © mrprintables 2013
All rights reserved. For personal use only.
Strickly not for sale or commercial use.

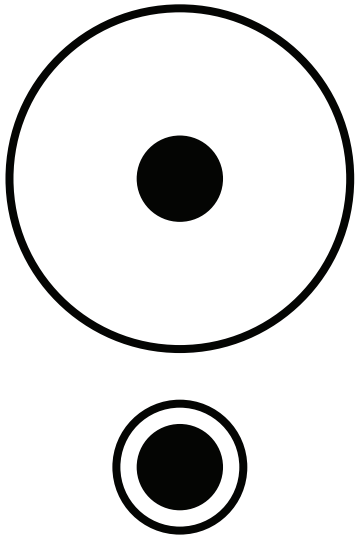

Which black dot is smaller?

They are the same size!

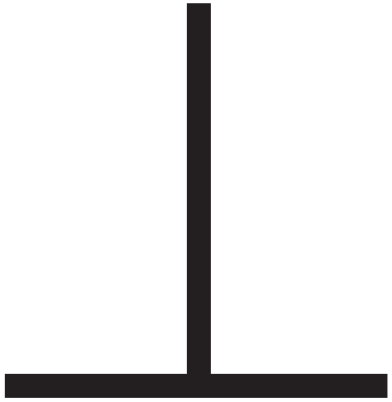

Which line is longer?
The vertical or horizontal one?

They are the same length!

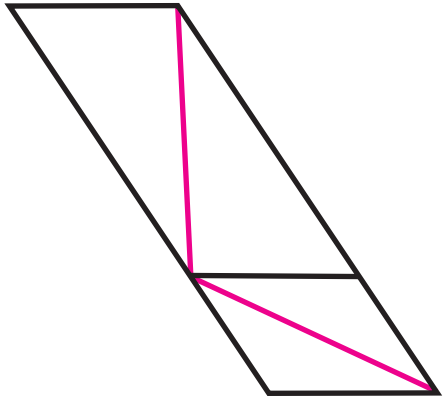

Which pink line is longer?

They are the same length!

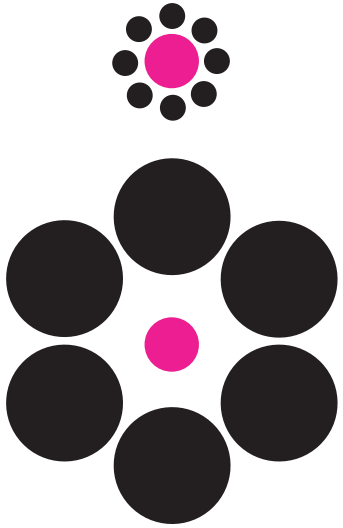

Which pink dot is bigger?

They are the same size!

MR PRINTABLES
mrprintables.com

Optical Illusion Lunchbox Notes

http://www.mrprintables.com/optical-illusion-lunchbox-notes.html

Copyright © mrprintables 2013
All rights reserved. For personal use only.
Strickly not for sale or commercial use.

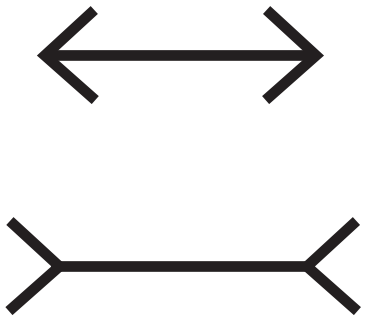

Which middle line is longer?

They are the same length!

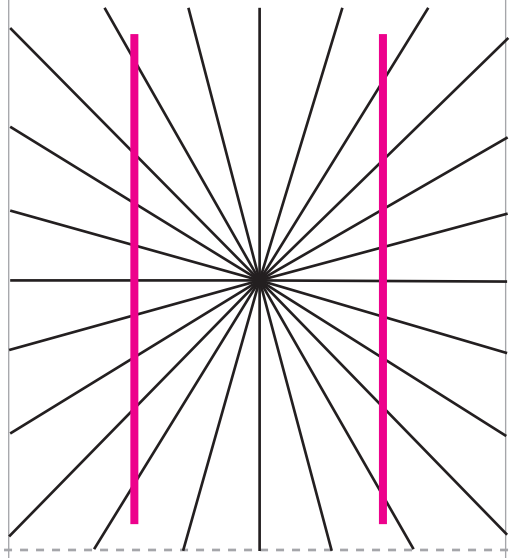

Are the pink lines are bent or straight?

They are straight!

mrprintables.com

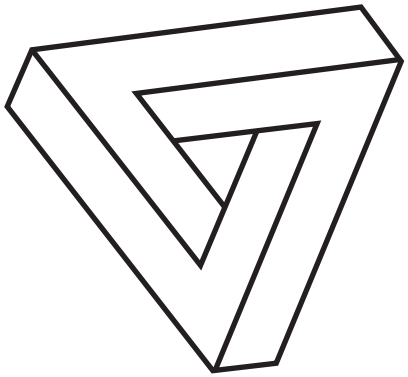

An impossible triangle!

mrprintables.com

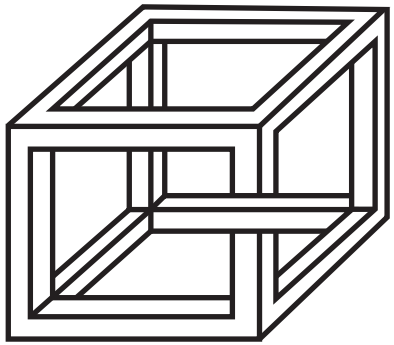

An impossible cube!

Do not host these files on your websites or blogs and do not link directly to our pdf files.
Please read full terms & conditions for using this pdf on
www.mrprintables.com/terms-conditions.html
Thank you & Enjoy!

MR PRINTABLES
mrprintables.com

Optical Illusion Lunch Box Notes

http://www.mrprintables.com/optical-illusion-lunchbox-notes.html

Copyright © mrprintables 2013
All rights reserved. For personal use only.
Strickly not for sale or commercial use.

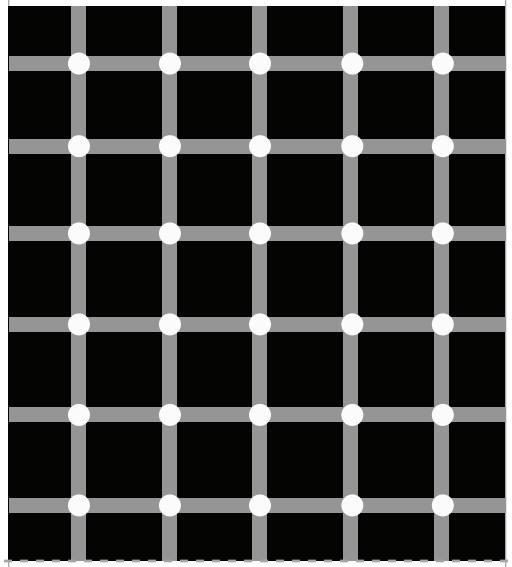

How many black dots are there?

There are no black dots!
Look closely at each white dot.

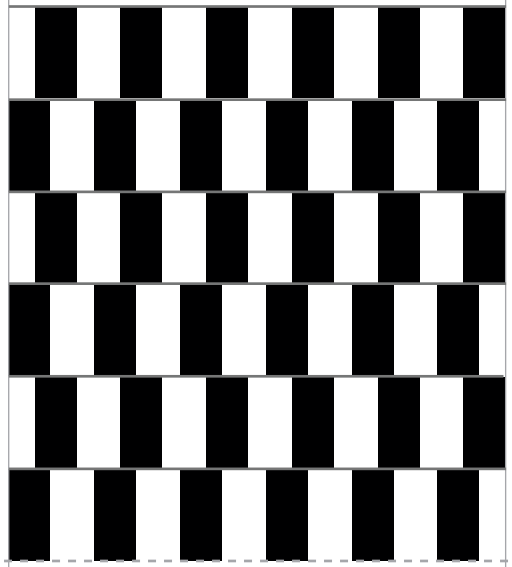

Are the horizontal lines parallel to each other?

Yes they are!

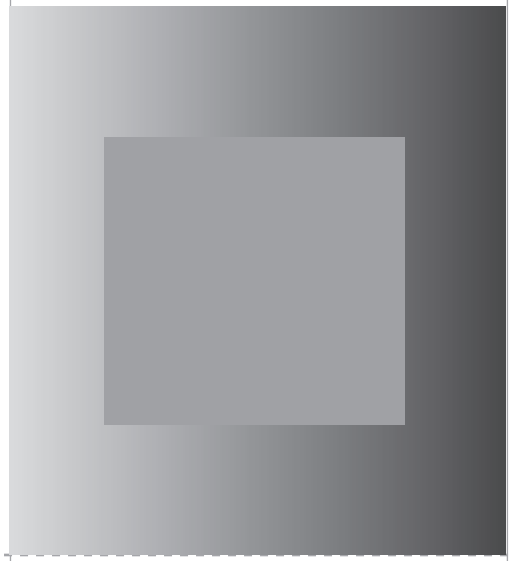

Which side of the small square is darker?

There is no difference!

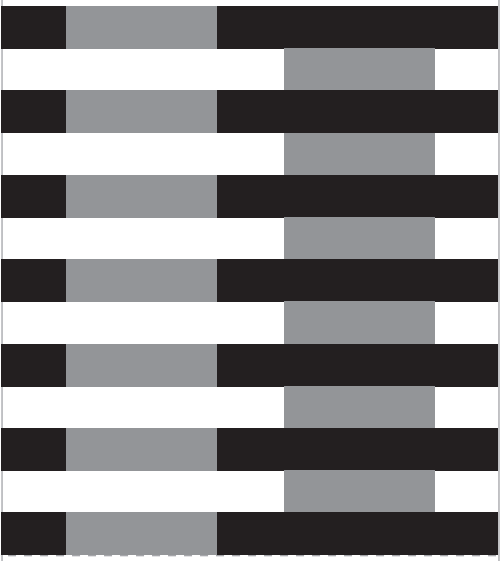

Which grey blocks are lighter?

They are the same!